Grade 1, Day 11 Math

Task 1:

Directions: Watch this video: https://watchkin.com/1c77dfab1d

Task 2:

Directions: Fill in the blanks with the correct time to the hour.

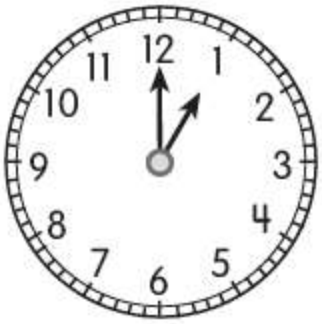

_____ o'clock

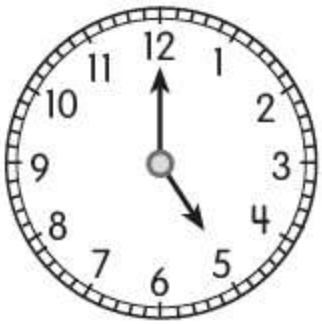

_____ o'clock

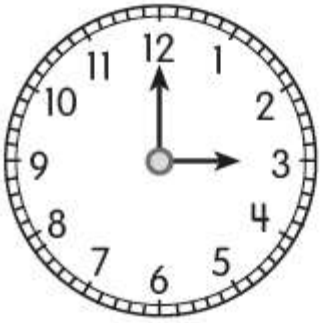

_____ o'clock

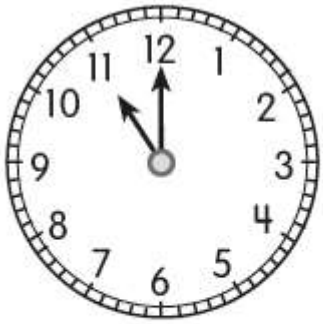

_____ o'clock

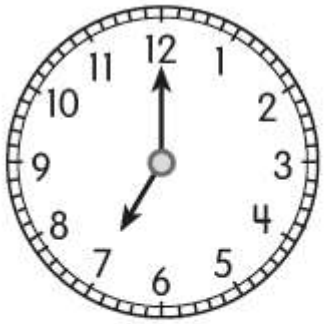

_____ o'clock

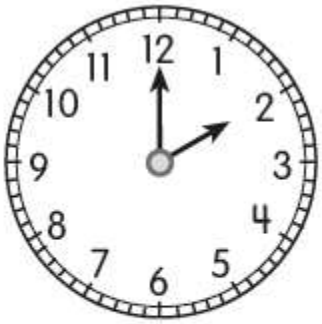

_____ o'clock

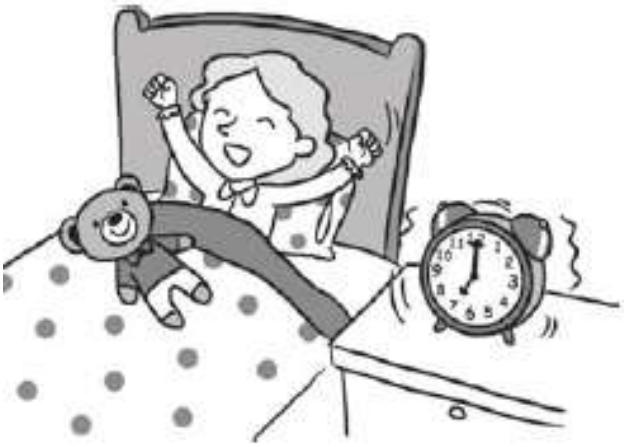

Look at Pauline. This is what Pauline does on Saturday. Fill in the blanks to complete the sentence.

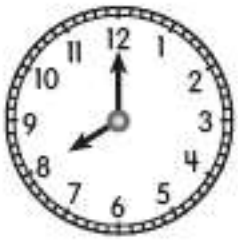

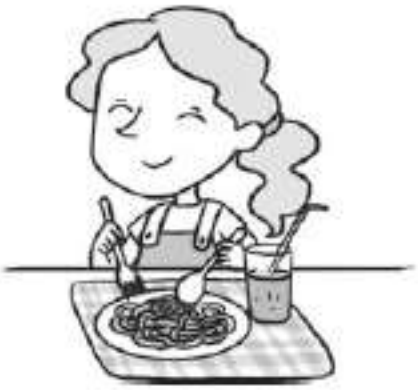

Pauline wakes up at

_____.

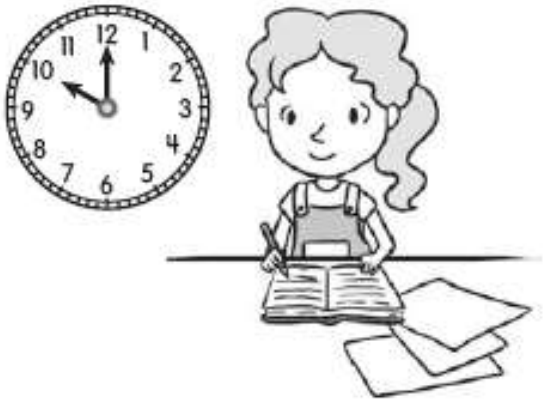

She eats her breakfast at

_____.

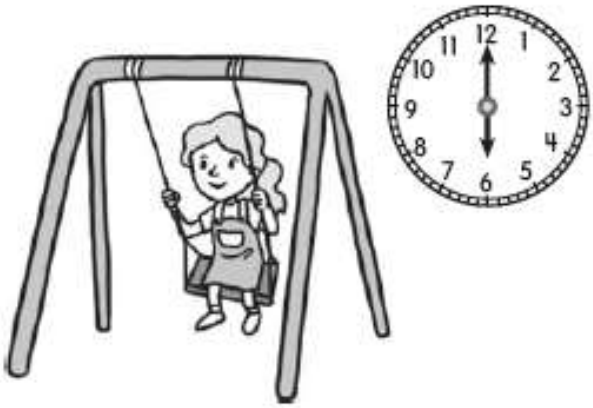

She does her homework at

_____.

She goes to the playground at

_____.

Task 3:

Directions: Telling time to the half-hour. Match the clock by drawing a line to the correct time.

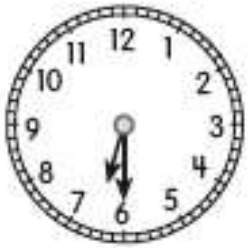

half past 9

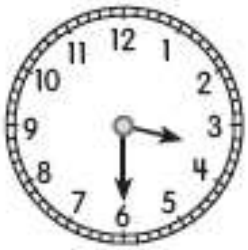

half past 4

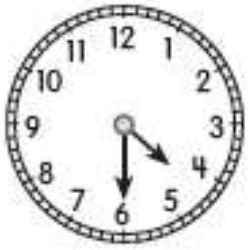

half past 3

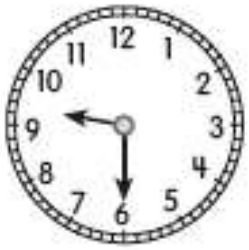

half past 6

Task 4:

Directions: Telling time to the half-hour. Write the correct time shown on the analog clock.

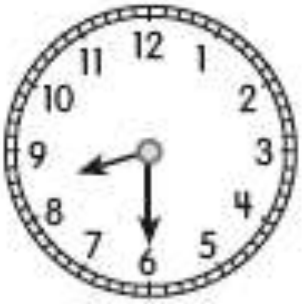

half past _____

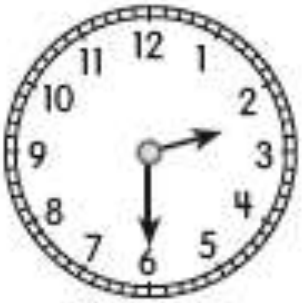

half past _____

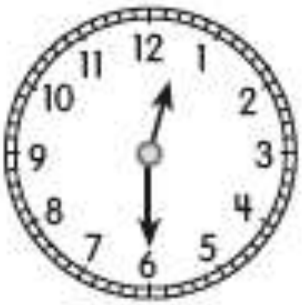

half past _____

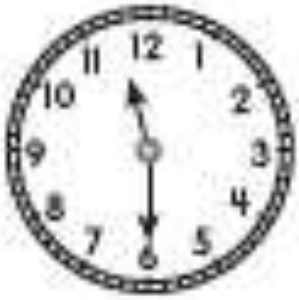

half past _____

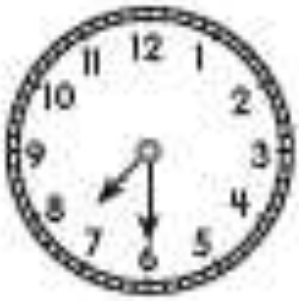

half past _____

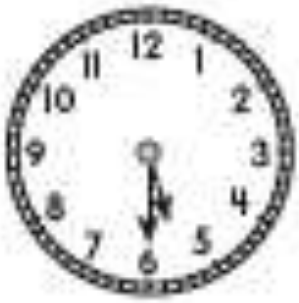

half past _____

Task 5:

Directions: Telling time to the hour and half-hour using digital clocks.

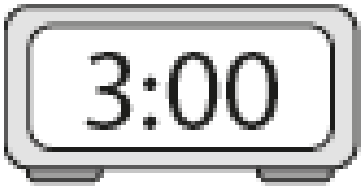

_____ o'clock

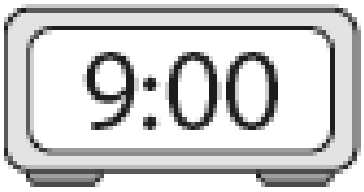

_____ o'clock

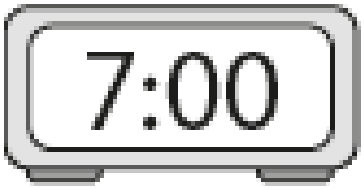

_____ o'clock

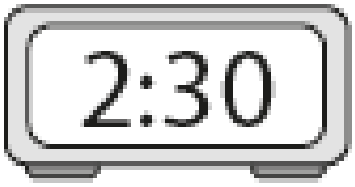

half past _____

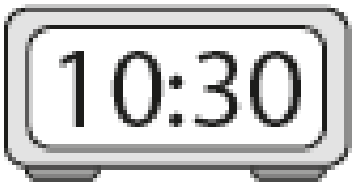

half past _____

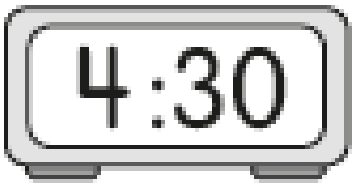

half past _____

Task 6:

Directions: Identify the coins by drawing a line to match the coin to its name.

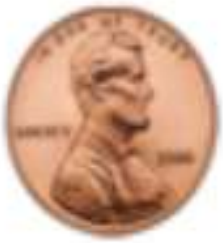

Quarter

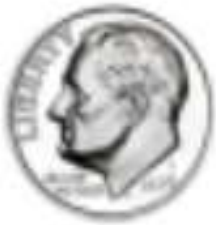

Nickel

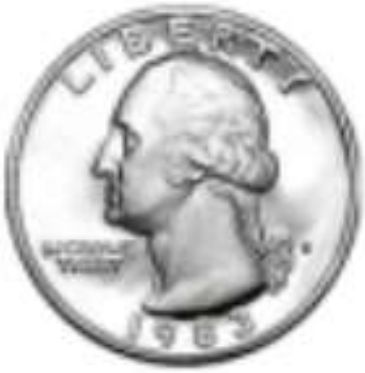

Dime

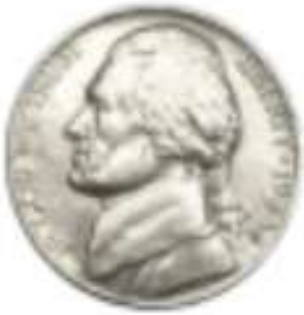

Penny

Task 7: Extra: Only do this activity if you want more practice.

Directions: Telling time to the hour and half-hour. Write the digital time shown on the analog clock.

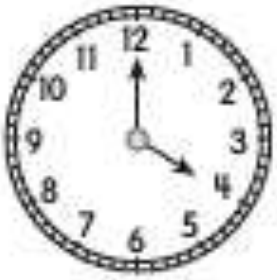

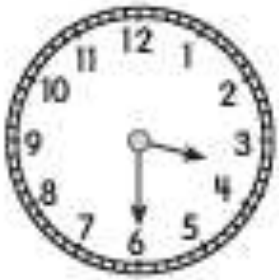

:

:

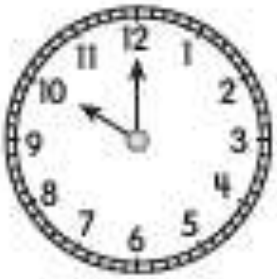

:

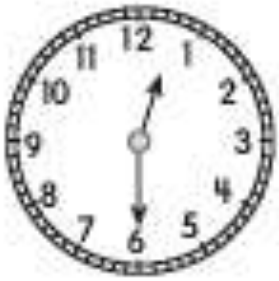

:

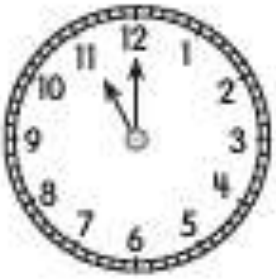

:

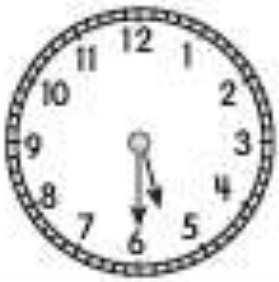

:

Task 8: Extra: Only do this activity if you want more practice.

Directions: Count the coins to tell the amount. Write the amount using dollar and cents notation. Bonus: Can you draw the coins for the given amount?

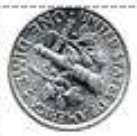	one dime ten cents 10¢	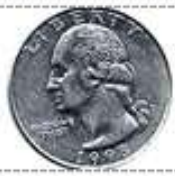	one quarter twenty-five cents 25¢

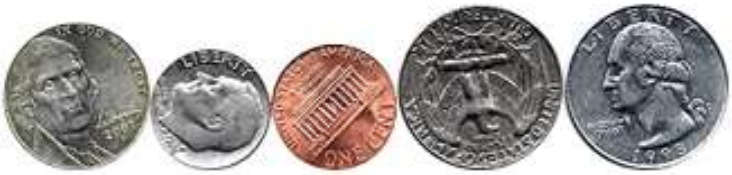			
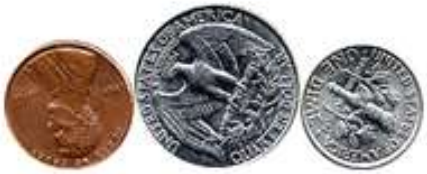			
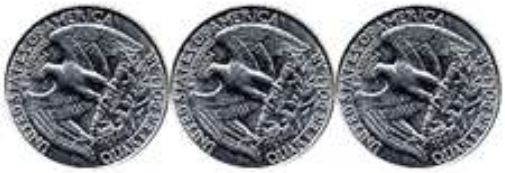			
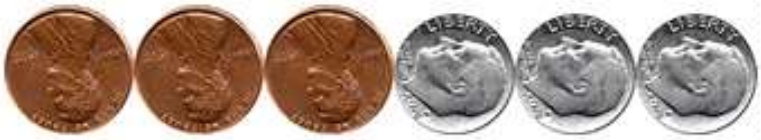			
		$0.38	

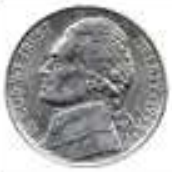	one nickel five cents 5¢	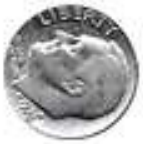	one dime ten cents 10¢	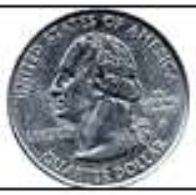	one quarter twenty-five cents 25¢

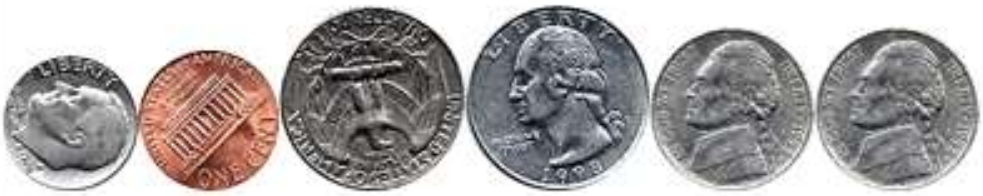	
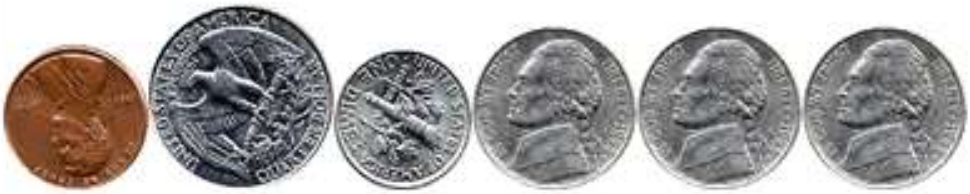	
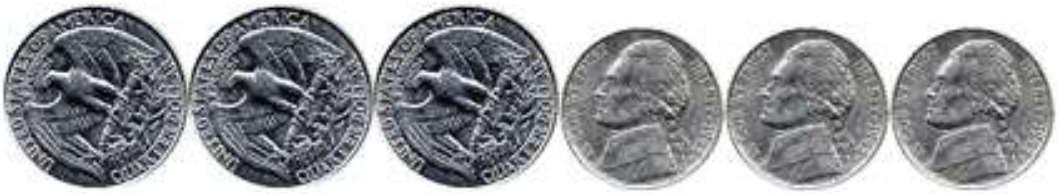	
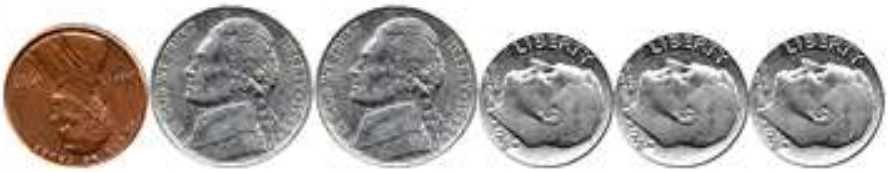	
	$0.86